


**ESTIMATING AND COUNTING**

Here is a group of 5 crabs on the sand.




Look at the crabs below. Without counting, circle about how many crabs you think are on the sand. Then count them and write the number on the line.

7

9

11



1. Number of crabs \_\_\_\_\_

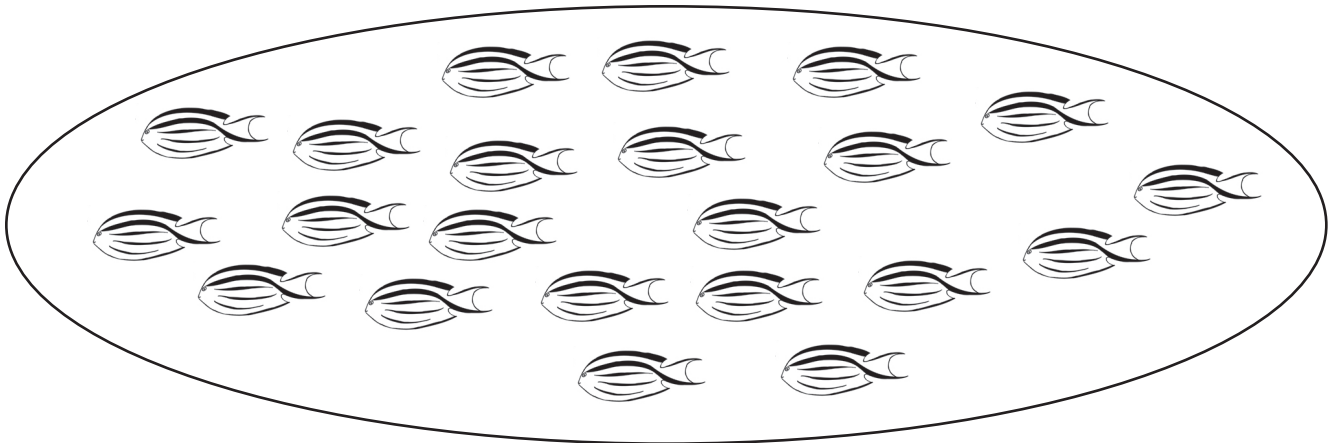
### ESTIMATING HOW MANY

Look at the schools of fish below. Without counting them, circle about how many fish you think are in each school. Then count the fish and write the number on the line.

10

20

30




2. Number of fish \_\_\_\_\_

15

20

25



3. Number of fish \_\_\_\_\_